Experiment 09: Angular momentum

TEAL
MIT Studio Physics
8.01T

Goals

- Investigate conservation of angular momentum and kinetic energy in rotational collisions.

- Measure and calculate moments of inertia.

- Measure and calculate non-conservative work in an inelastic collision.

Apparatus

- Connect output of phototransistor to channel A of 750.
- Connect output of tachometer generator to channel B of 750.
- Connect power supply.
- Red button is pressed: Power is applied to motor.
- Red button is released: Rotor coasts: Read output voltage using DataStudio.

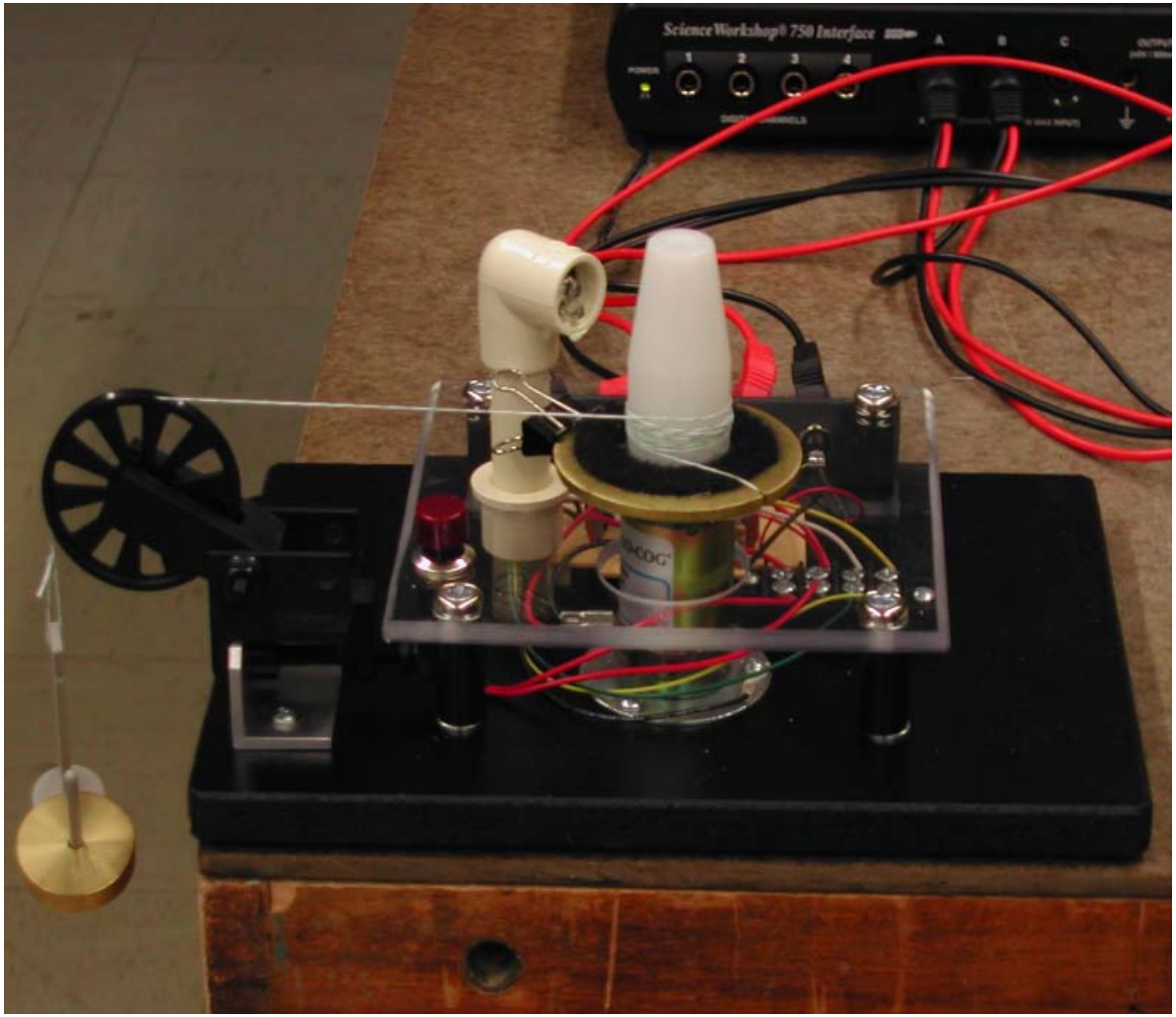

- Use black sticker or tape on white plastic rotor for generator calibration.

Calibrate tachometer-generator

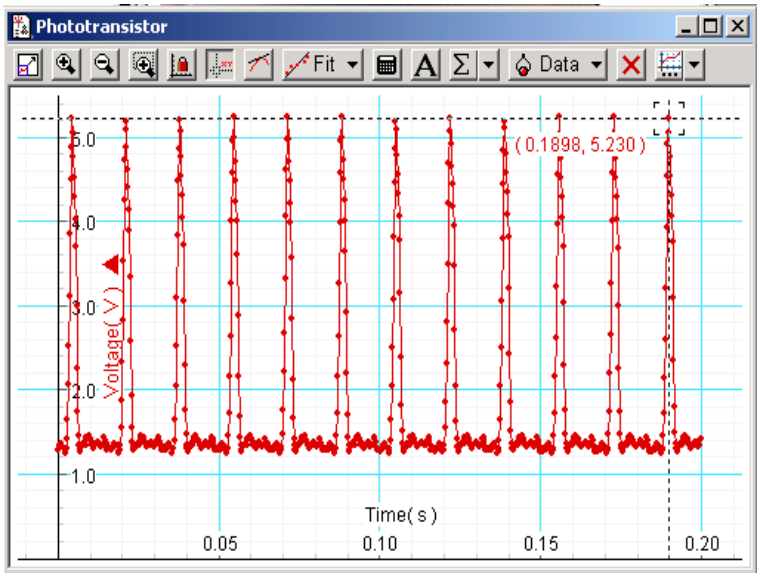

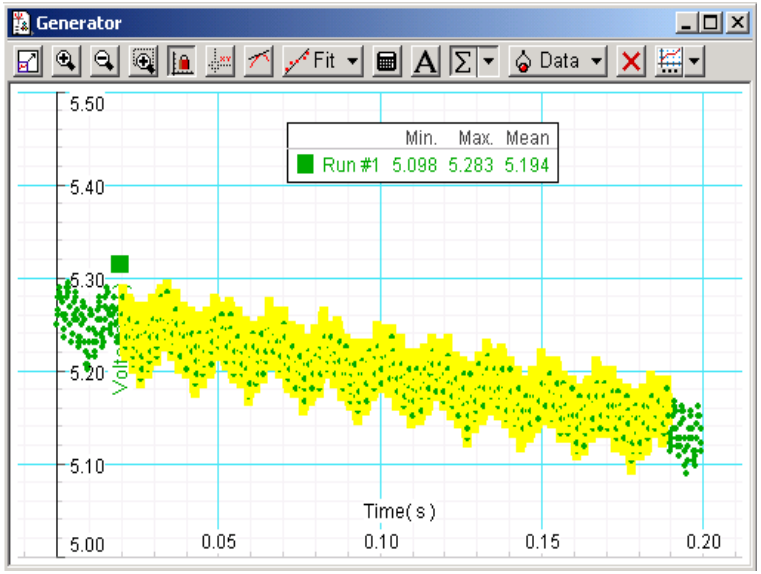

- Spin motor up to full speed, let it coast. Measure and plot voltages for 0.25 s period. Sample Rate: 5000 Hz, and Sensitivity: Low.

- Time 10 periods to measure ω.
- Then calculate ω for 1 V output.
- Average the output voltage over the same 10 periods.

Measure rotor I_R

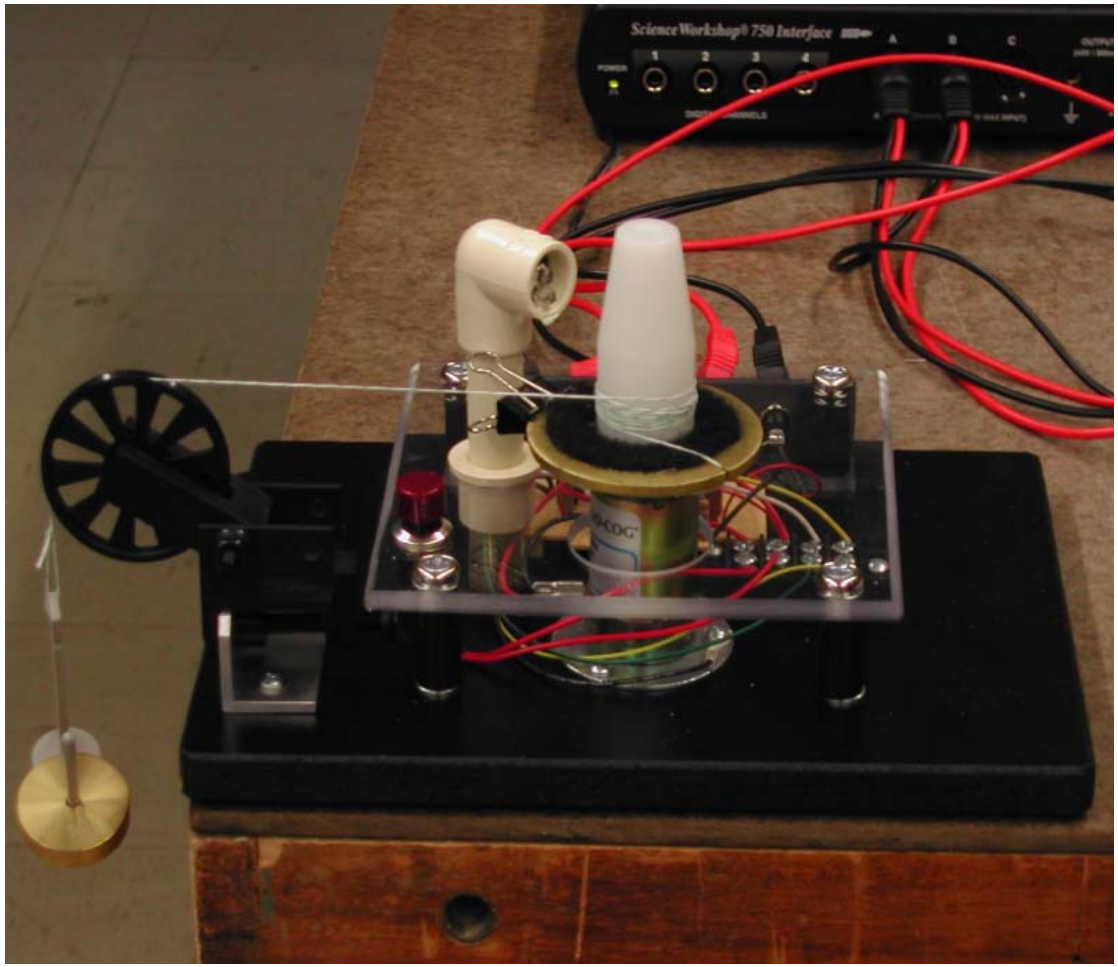

- Plot only the generator voltage for rest of experiment.
- Use a 55 gm weight to accelerate the rotor.
- Settings:
  - Sensitivity: Low
  - Sample rate 500 Hz.
  - Delayed start: None
  - Auto Stop: 4 seconds

- Start DataStudio and let the weight drop.

Understand graph output to

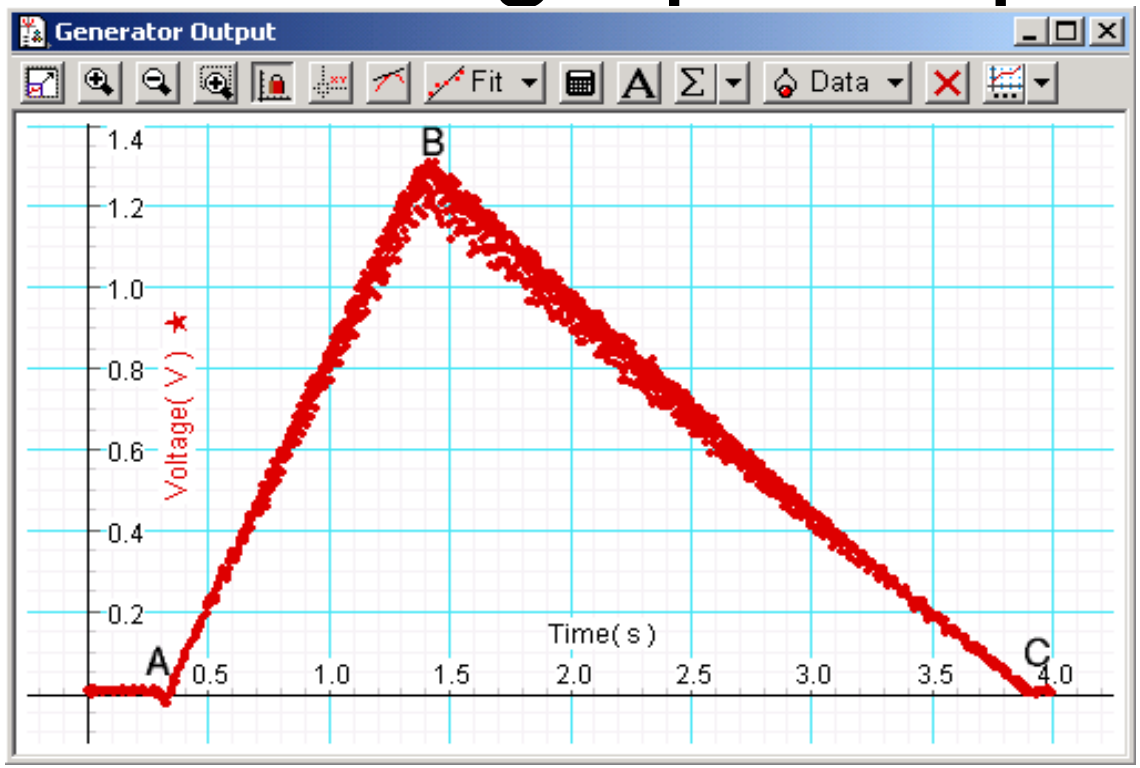

- Generator voltage while measuring I_R. What is happening:
  1. Along line A-B ?
  2. At point B ?
  3. Along line B-C ?

- How do you use this graph to find I_R ?

Measure I_R results

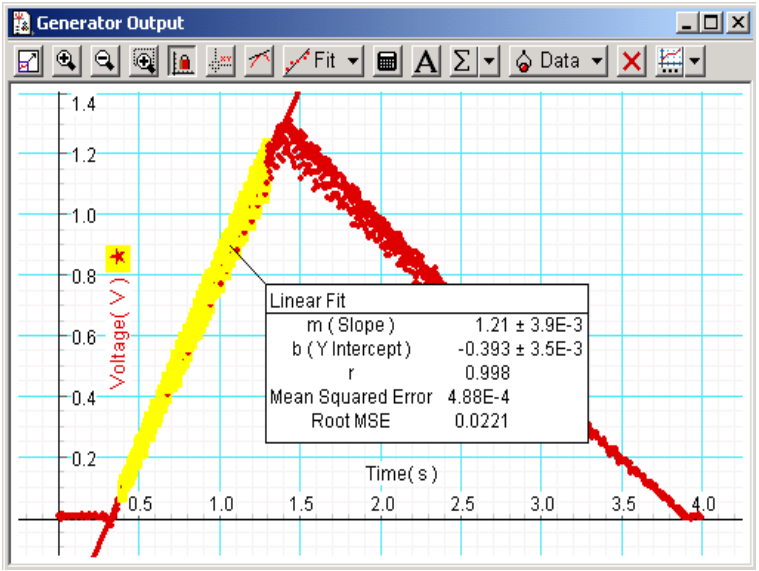

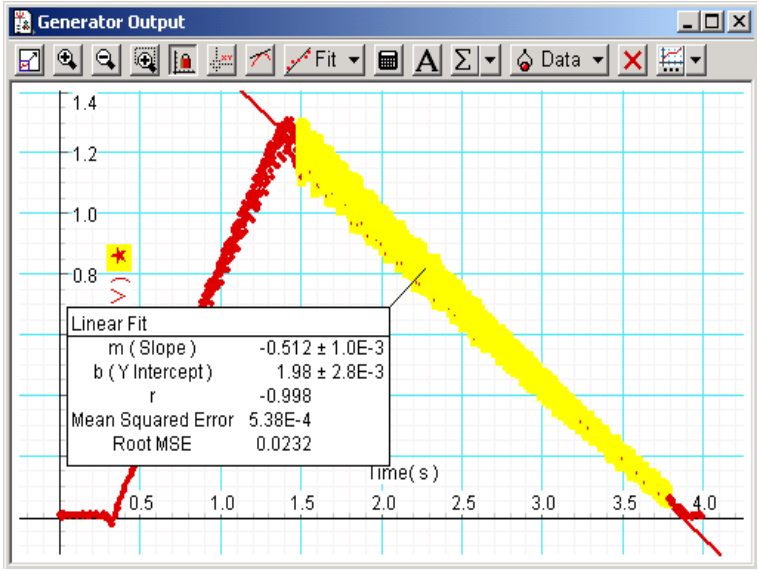

- Measure and record α_{up} and α_{down}.
- For your report, calculate I_R:

$$\tau_f = I_R \alpha_{\text{down}} \qquad I_R = \frac{mr(g - r\alpha_{\text{up}})}{\alpha_{\text{up}} - |\alpha_{\text{down}}|}$$

Fast collision

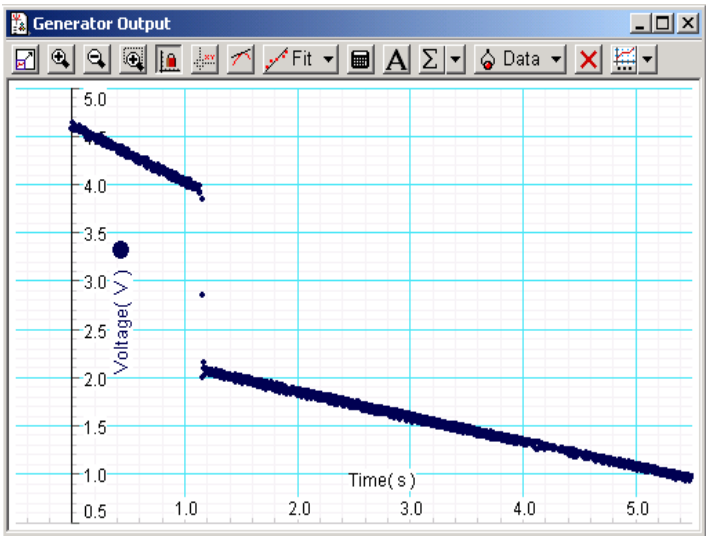

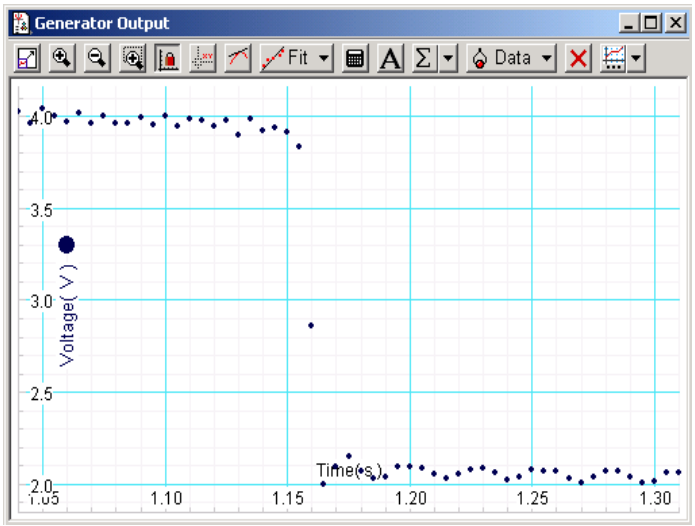

Sensitivity	Sample Rate	Delayed Start	Auto Stop
Low	200 Hz	1 sec	Falls below 0.5V

Find ω_1 (before) and ω_2 (after), estimate δt for collision.

Calculate

$$I_W = \frac{1}{2} m\omega(r_o^2 + r_i^2)$$

Slow collision

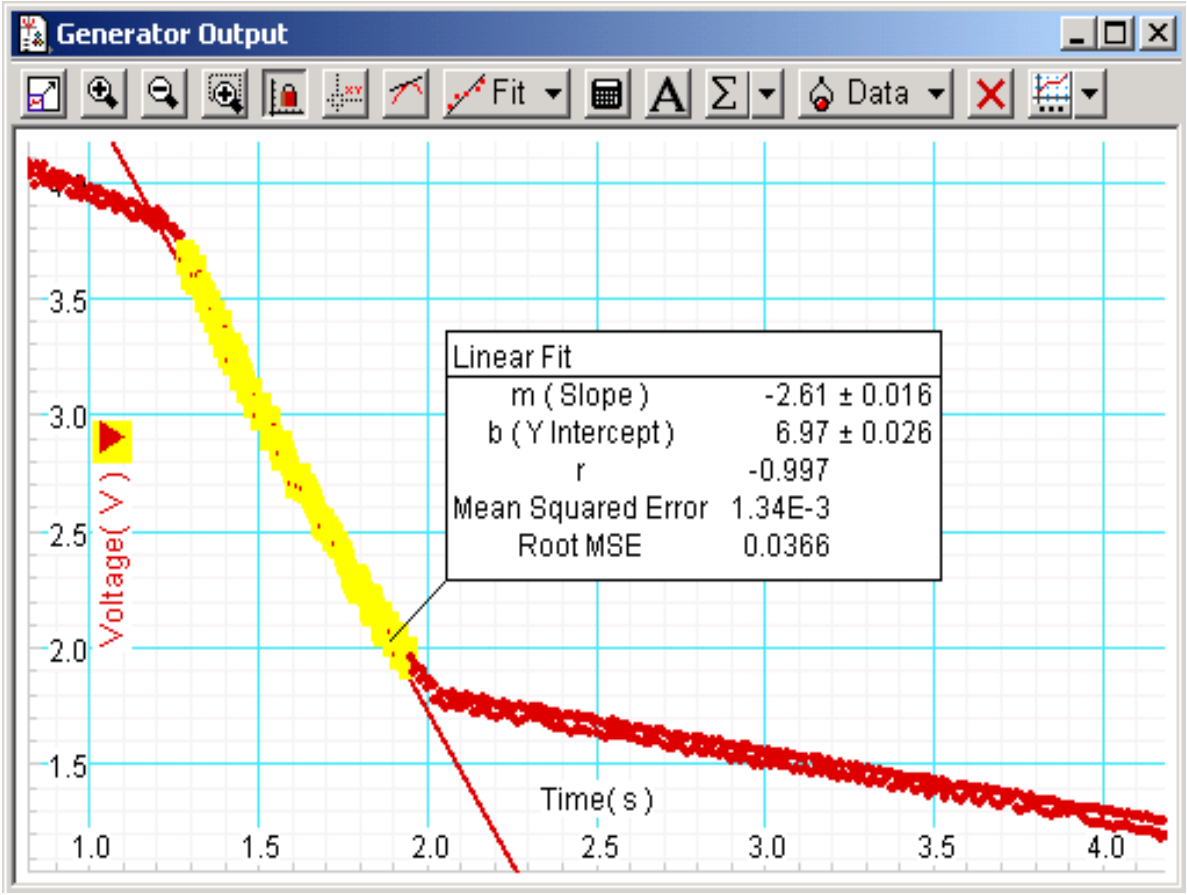

- Find ω_1 and ω_2 , measure δt , fit or measure to find a_c.
- Keep a copy of your results for the homework problem.